# Welche gehören zusammen? 1

- Vergleiche die Würfelnetze in jeder Reihe miteinander. – Welche gehören zusammen? Kreuze in der gleichen Farbe an.

**1**

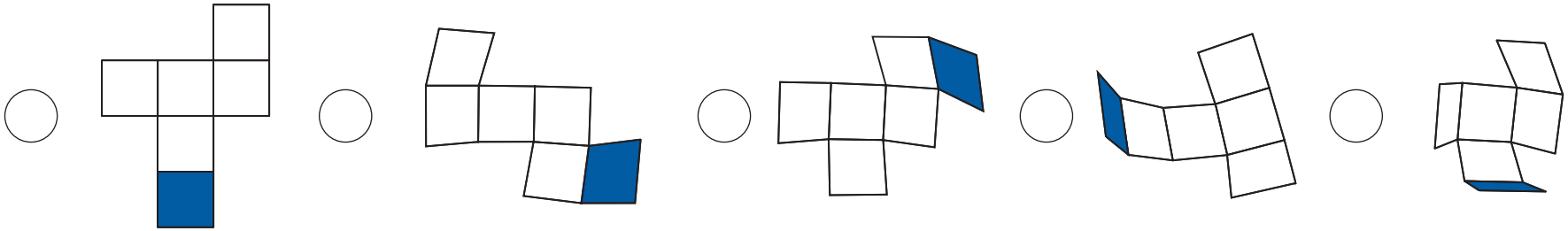

**2**

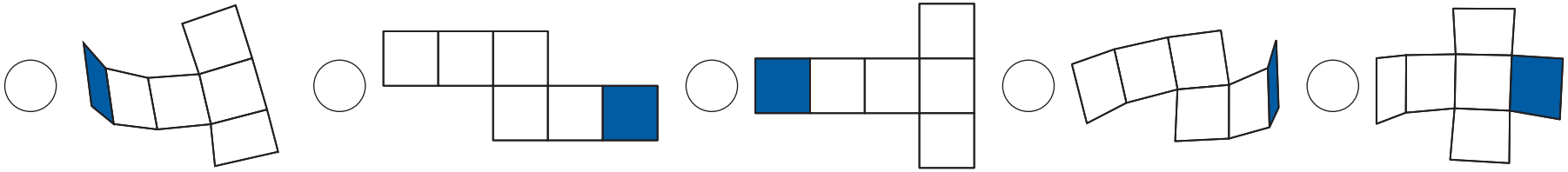

**3**

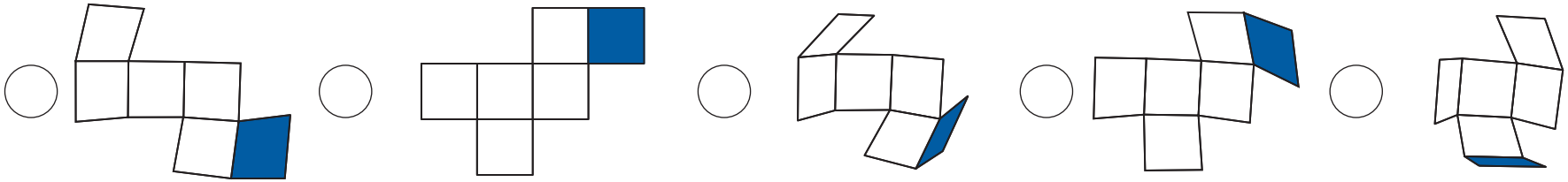

# Welche gehören zusammen? 2

- Vergleiche die Würfelnetze in jeder Reihe miteinander. – Welche gehören zusammen? Kreuze in der gleichen Farbe an.

**1**

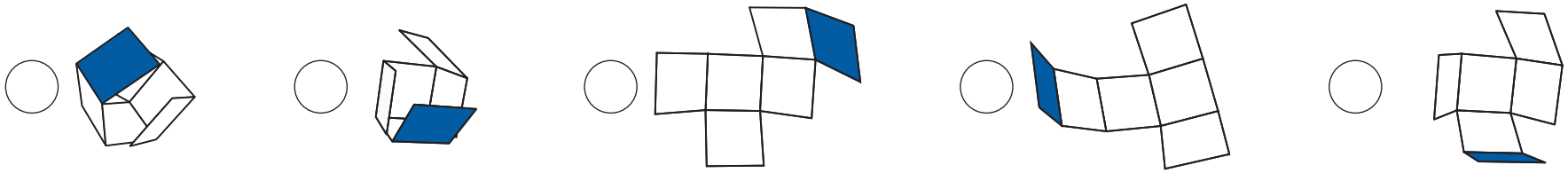

**2**

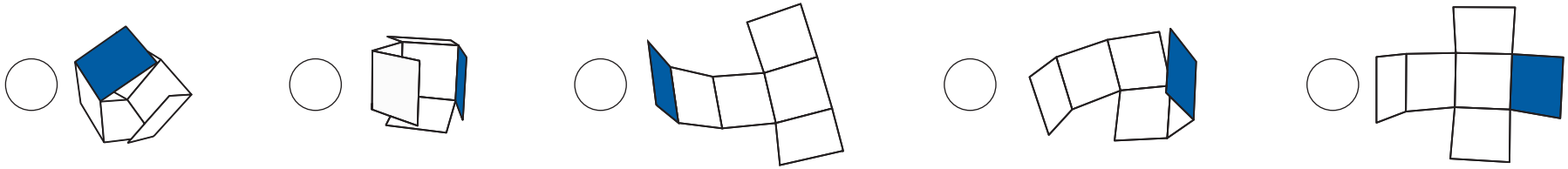

**3**

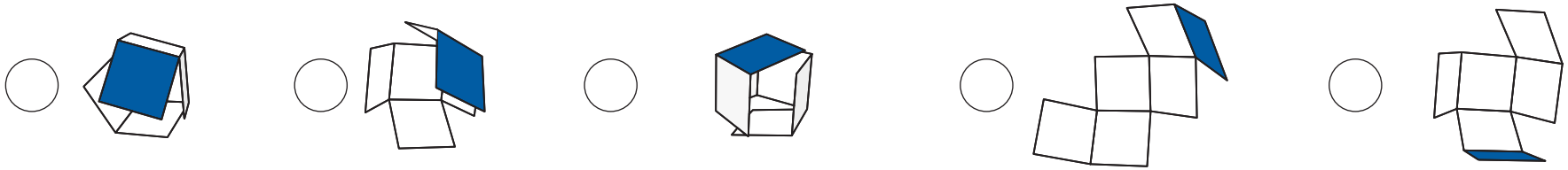